Scanned by CamScanner

Rotations

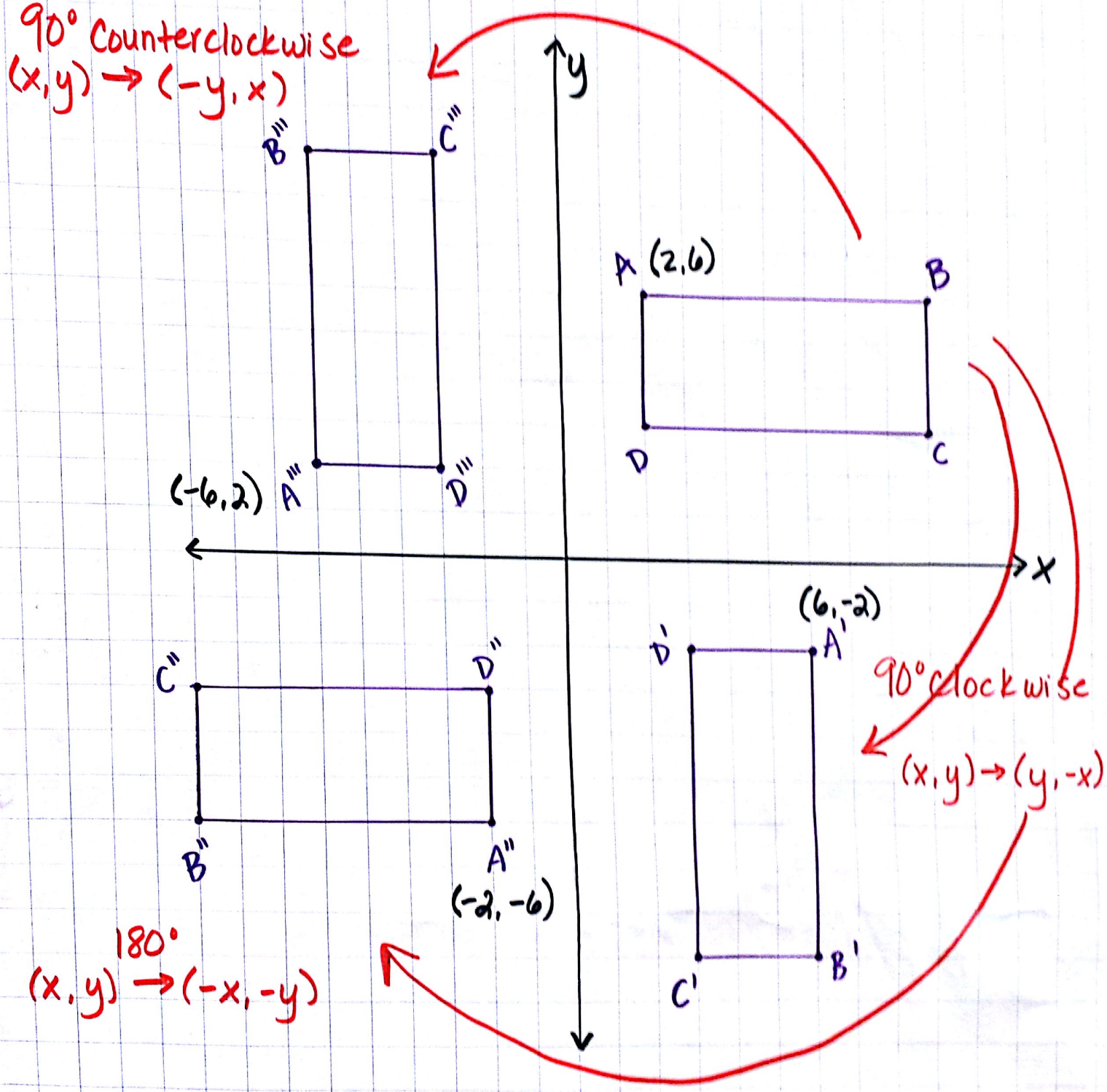